Graph Each Equation & Show ALL IMPORTANT POINTS:

NAME _____

1. $y = 2\tan x$

2. $y = \tan 2x$

3. $y = 3 + \sin 2x$

4. $-3\cos \frac{1}{2}x$

5. $y = \sin(2x + \pi)$

6. $y = \cos 2x + 1$

*Make Sure to label All Critical Points Clearly.